NAME _____ DATE _____

ARRAY DRAWS WITH OBJECTS

Learn skills in drawing arrays as per the guide lines.

Example:

Complete each sentence. Explain your thinking using pictures, numbers or words.

a)

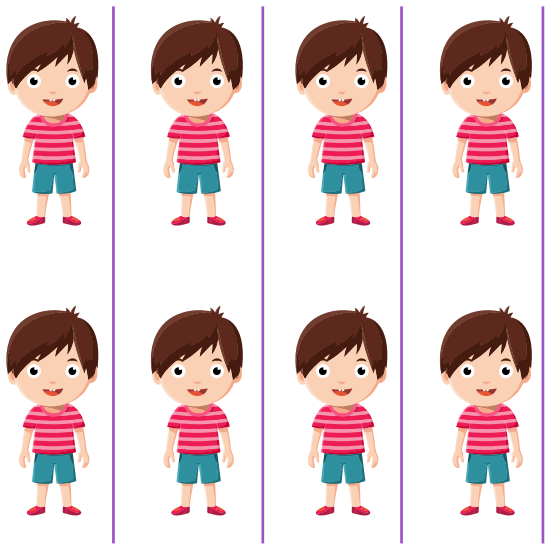

2 groups of 4 make 8.

b)

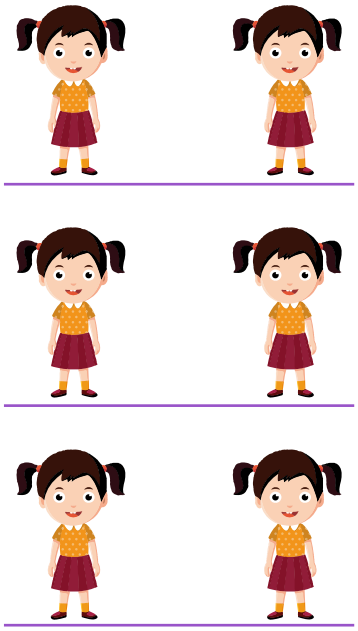

3 groups of 2 make 6.

---

1) Complete each sentence. Explain your thinking using pictures, numbers or words.

a)

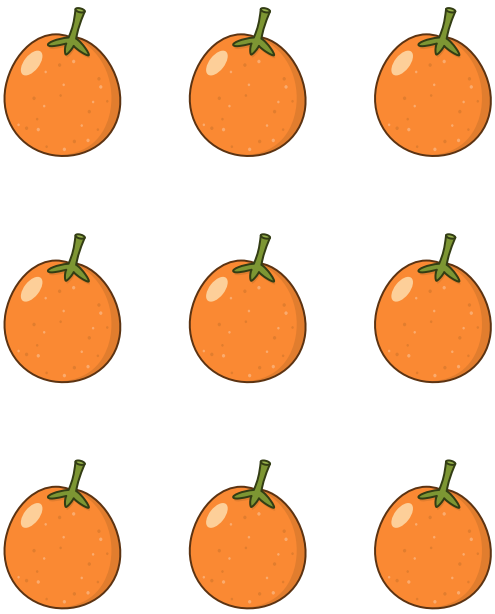

3 groups of 3 make __.

b)

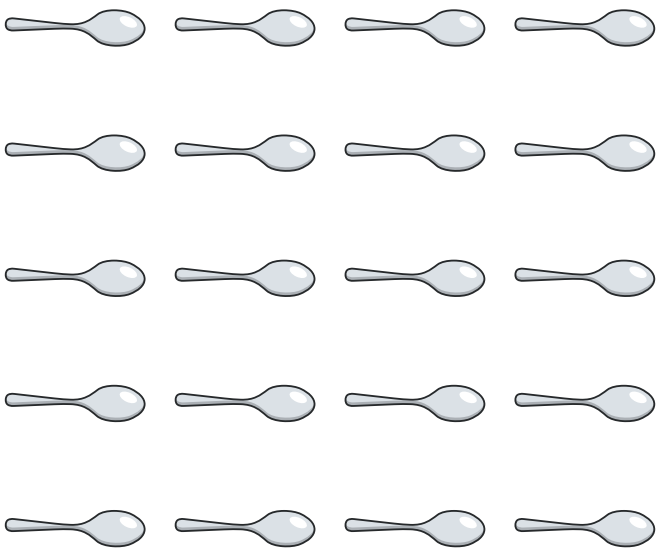

__ groups of 4 make 20.

edubuzzkids.com © 2015. All Rights Reserved.